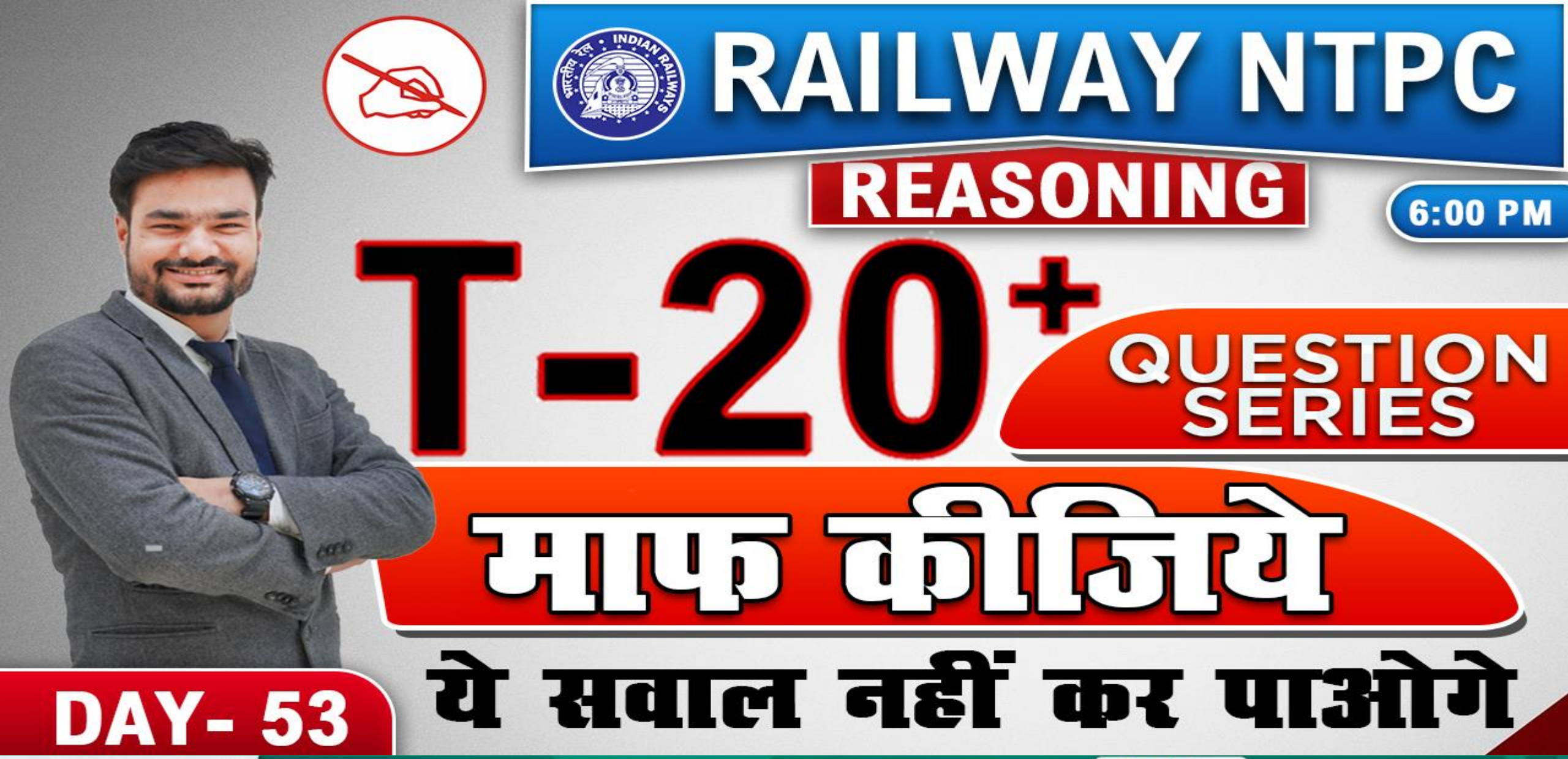
RAILWAY NTPC
REASONING
6:00 PM
T-20+
QUESTION SERIES
माफ कीजिये
ये सवाल नहीं कर पाओगे
DAY- 53
Mahendra's
ENSURE YOUR SUCCESS WITH- VIDEO GURU
VIDEO GURU
A COMPLETE VIDEO CLASS FOR YOUR PREPARATION
Subscribe BUTTON
BOOST YOUR PREPARATIONS WITH MAHENDRAS: STUDY MATERIAL, E-MICA, E-NEWS, BAGS & MUCH MORE. VISIT NOW: myshop.mahendras.c

Mahendra's STUDENT PORTAL

Analyse Your Speed Test, Analyse Your Performance

View Explanation

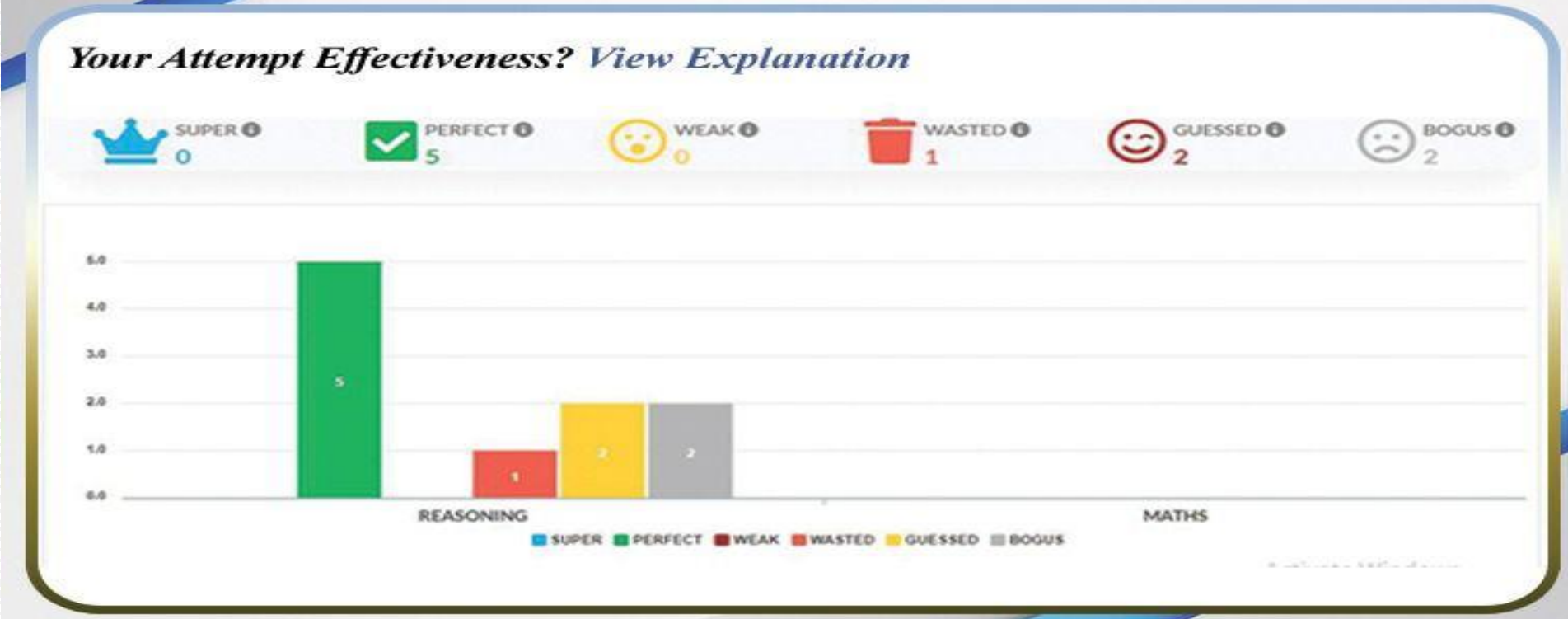

Visit stportal.mahendras.org

Mahendra's ENSURE YOUR SUCCESS WITH- VIDEO GURU

VIDEO GURU A COMPLETE VIDEO CLASS FOR YOUR PREPARATION

Subscribe BUTTON BOOST YOUR PREPARATIONS WITH MAHENDRAS: STUDY MATERIAL, E-MICA, E-NEWS, BAGS & MUCH MORE. VISIT NOW: myshop.mahendras.c

अपने जीवन का लक्ष्य निर्धारित करो
और सभी दूसरे विचार को अपने दिमाग से
निकाल दो यही सफलता की पूंजी है |

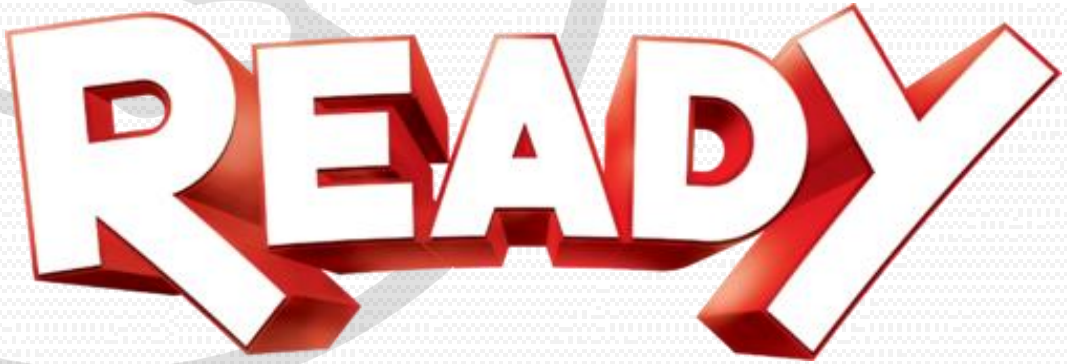

Mahendra's ENSURE YOUR SUCCESS WITH- VIDEO GURU VIDEO GURU A COMPLETE VIDEO CLASS FOR YOUR PREPARATION
Subscribe BUTTON BOOST YOUR PREPARATIONS WITH MAHENDRAS: STUDY MATERIAL, E-MICA, E-NEWS, BAGS & MUCH MORE. VISIT NOW: myshop.mahendras.c

1 In the following question, select the related word pair from the given alternatives.

निम्नलिखित प्रश्न में, दिए गए विकल्पों में से सम्बंधित शब्द युग्म का चयन करें

(A) Hindukush हिंदूकुश

(B) Himalaya हिमालय

(C) Kilimanjaro किलिमंजारो

(D) Karakoram काराकोरम

Mahendra's ENSURE YOUR SUCCESS WITH- VIDEO GURU VIDEO GURU A COMPLETE VIDEO CLASS FOR YOUR PREPARATION
Subscribe BUTTON BOOST YOUR PREPARATIONS WITH MAHENDRAS: STUDY MATERIAL, E-MICA, E-NEWS, BAGS & MUCH MORE. VISIT NOW: myshop.mahendras.c

2

In the following question, select the related word pair from the given alternatives.

निम्नलिखित प्रश्न में, दिए गए विकल्पों में से सम्बंधित शब्द युग्म का चयन करें

? , Ethane, Propane, Butane ? , इथेन, प्रोपेन, ब्यूटेन

(a) Methyl / मिथाइल

(b) Benzene/ बेंज़ीन

(c) Methane / मीथेन

(d) Octane / ऑक्टेन

Mahendra's ENSURE YOUR SUCCESS WITH- VIDEO GURU VIDEO GURU A COMPLETE VIDEO CLASS FOR YOUR PREPARATION
Subscribe BUTTON BOOST YOUR PREPARATIONS WITH MAHENDRAS: STUDY MATERIAL, E-MICA, E-NEWS, BAGS & MUCH MORE. VISIT NOW: myshop.mahendras.c

3 a b _ a a _ a a a _ a _ a b _ a

A. a b b a b

B. a b a a a

C. a a b b a

D. a b b a a

Mahendra's ENSURE YOUR SUCCESS WITH- VIDEO GURU VIDEO GURU A COMPLETE VIDEO CLASS FOR YOUR PREPARATION
Subscribe BUTTON BOOST YOUR PREPARATIONS WITH MAHENDRAS: STUDY MATERIAL, E-MICA, E-NEWS, BAGS & MUCH MORE. VISIT NOW: myshop.mahendras.c

4

In the following question, select the related word pair from the given alternatives.

निम्नलिखित प्रश्न में, दिए गए विकल्पों में से सम्बंधित शब्द युग्म का चयन करें

47 : 65 : : 59 : ?

(a) 95

(b) 110

(c) 106

(d) 118

Mahendra's ENSURE YOUR SUCCESS WITH- VIDEO GURU VIDEO GURU A COMPLETE VIDEO CLASS FOR YOUR PREPARATION
Subscribe BUTTON BOOST YOUR PREPARATIONS WITH MAHENDRAS: STUDY MATERIAL, E-MICA, E-NEWS, BAGS & MUCH MORE. VISIT NOW: myshop.mahendras.c

5

7, 2 = 59 ;

9, 1 = 810 ;

5, 4 = ?

5, 3 = 28 ;

2, 1 = 13 ;

(a) 19

(b) 9

(c) 20

(d) 239

Mahendra's ENSURE YOUR SUCCESS WITH- VIDEO GURU VIDEO GURU A COMPLETE VIDEO CLASS FOR YOUR PREPARATION

Subscribe BUTTON BOOST YOUR PREPARATIONS WITH MAHENDRAS: STUDY MATERIAL, E-MICA, E-NEWS, BAGS & MUCH MORE. VISIT NOW: myshop.mahendras.c

6 B _ CCABB _ CABBC _ AB _ CCA

A. BCCB

B. BCBC

C. BBCC

D. BBBC

Mahendra's ENSURE YOUR SUCCESS WITH- VIDEO GURU VIDEO GURU A COMPLETE VIDEO CLASS FOR YOUR PREPARATION
Subscribe BUTTON BOOST YOUR PREPARATIONS WITH MAHENDRAS: STUDY MATERIAL, E-MICA, E-NEWS, BAGS & MUCH MORE. VISIT NOW: myshop.mahendras.c

7

Hansh's birthday is on Monday 5th June. On what day of the week will be Tushar's Birthday in the same year if Tushar was born on 11th December? हंश का जन्मदिन सोमवार 5 जून को है। समान वर्ष में तुषार का जन्मदिन सप्ताह के किस दिन होगा यदि तुषार का जन्म 11 दिसम्बर को हुआ है?

(a) Sunday/ रविवार

(b) Wednesday/ बुधवार

(c) Monday / सोमवार

(d) Tuesday/ मंगलवार

Mahendra's ENSURE YOUR SUCCESS WITH- VIDEO GURU VIDEO GURU A COMPLETE VIDEO CLASS FOR YOUR PREPARATION
Subscribe BUTTON BOOST YOUR PREPARATIONS WITH MAHENDRAS: STUDY MATERIAL, E-MICA, E-NEWS, BAGS & MUCH MORE. VISIT NOW: myshop.mahendras.c

8

In the following question, select the related word pair from the given alternatives.

निम्नलिखित प्रश्न में, दिए गए विकल्पों में से सम्बंधित शब्द युग्म का चयन करें

? , Planning, Strategy, Marketing, Finance

? , योजना, रणनीति, विपणन, वित्त

(a) Realization/ वसूली

(b) Success/ सफलता

(c) Failure / असफलता

(d) Idea/ विचार

Mahendra's ENSURE YOUR SUCCESS WITH- VIDEO GURU VIDEO GURU A COMPLETE VIDEO CLASS FOR YOUR PREPARATION
Subscribe BUTTON BOOST YOUR PREPARATIONS WITH MAHENDRAS: STUDY MATERIAL, E-MICA, E-NEWS, BAGS & MUCH MORE. VISIT NOW: myshop.mahendras.c

9

In the following question, select the related word pair from the given alternatives.

निम्नलिखित प्रश्न में, दिए गए विकल्पों में से सम्बंधित शब्द युग्म का चयन करें

5, 30, 155, 780, ?

(a) 4000

(b) 3905

(c) 3900

(d) 3805

Mahendra's ENSURE YOUR SUCCESS WITH- VIDEO GURU VIDEO GURU A COMPLETE VIDEO CLASS FOR YOUR PREPARATION
Subscribe BUTTON BOOST YOUR PREPARATIONS WITH MAHENDRAS: STUDY MATERIAL, E-MICA, E-NEWS, BAGS & MUCH MORE. VISIT NOW: myshop.mahendras.c

10

If 19#13=3; 25#3=11; 36#10=13; then what is the value of 7#3=?

यदि 19#13=3; 25#3=11; 36#10=13 है, तो 7#3=? का मान ज्ञात कीजिए।

(a) 21

(b) 2

(c) 26

(d) 39

Mahendra's ENSURE YOUR SUCCESS WITH- VIDEO GURU VIDEO GURU A COMPLETE VIDEO CLASS FOR YOUR PREPARATION

Subscribe BUTTON BOOST YOUR PREPARATIONS WITH MAHENDRAS: STUDY MATERIAL, E-MICA, E-NEWS, BAGS & MUCH MORE. VISIT NOW: myshop.mahendras.c

11

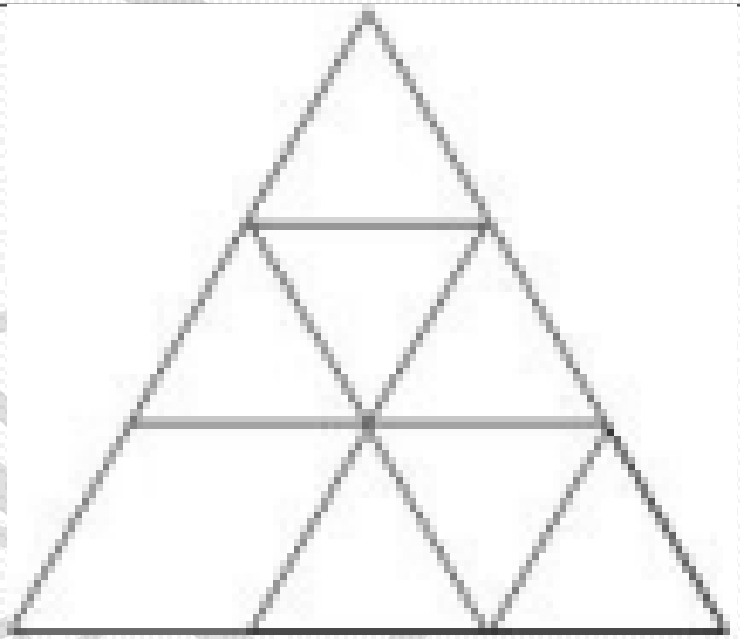

How many triangles are there in the given figure?

दी गई आकृति में कितने त्रिभुज हैं?

(a) 12

(b) 11

(c) 10

(d) 15

Mahendra's ENSURE YOUR SUCCESS WITH- VIDEO GURU VIDEO GURU A COMPLETE VIDEO CLASS FOR YOUR PREPARATION
Subscribe BUTTON BOOST YOUR PREPARATIONS WITH MAHENDRAS: STUDY MATERIAL, E-MICA, E-NEWS, BAGS & MUCH MORE. VISIT NOW: myshop.mahendras.c

12

5	7	8
4	6	6
2	3	?
10	14	12

A. 2

B. 4

C. 61

D. 3

Mahendra's ENSURE YOUR SUCCESS WITH- VIDEO GURU VIDEO GURU A COMPLETE VIDEO CLASS FOR YOUR PREPARATION
Subscribe BUTTON BOOST YOUR PREPARATIONS WITH MAHENDRAS: STUDY MATERIAL, E-MICA, E-NEWS, BAGS & MUCH MORE. VISIT NOW: myshop.mahendras.c

13 LU _ TUPLUBTU _ LUBT _ P _ UBTUP

A. PBUL

B. BPUL

C. LBPU

D. BUPL

Mahendra's ENSURE YOUR SUCCESS WITH- VIDEO GURU VIDEO GURU A COMPLETE VIDEO CLASS FOR YOUR PREPARATION
Subscribe BUTTON BOOST YOUR PREPARATIONS WITH MAHENDRAS: STUDY MATERIAL, E-MICA, E-NEWS, BAGS & MUCH MORE. VISIT NOW: myshop.mahendras.c

14

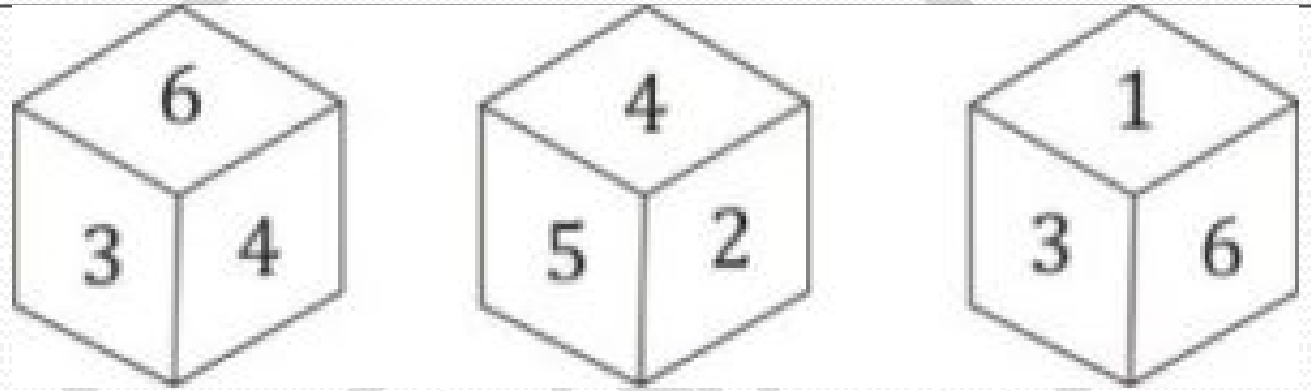

How many points will be on the face opposite to in face which contains 4 points?

4 अंक के विपरीत कौन सा अंक आएगा?

(A) 1

(B) 5

(C) 6

(D) 3

Mahendra's ENSURE YOUR SUCCESS WITH- VIDEO GURU VIDEO GURU A COMPLETE VIDEO CLASS FOR YOUR PREPARATION
Subscribe BUTTON BOOST YOUR PREPARATIONS WITH MAHENDRAS: STUDY MATERIAL, E-MICA, E-NEWS, BAGS & MUCH MORE. VISIT NOW: myshop.mahendras.c

15

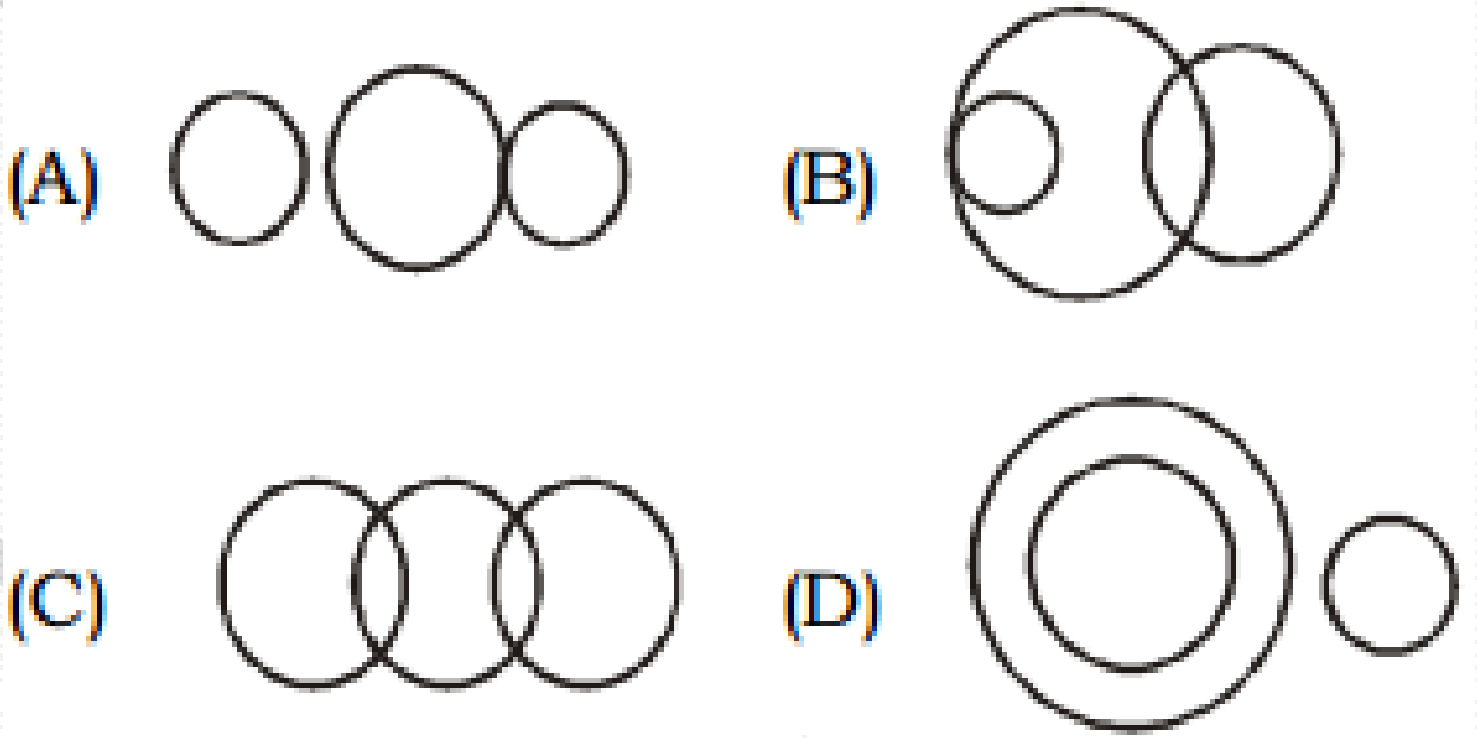

MATHS TEACHER, POPULAR MATHS TEACHER , UNPOPULAR MATHS TEACHER

गणित टीचर, प्रसिद्ध गणित टीचर, अलोकप्रिय गणित टीचर

Mahendra's
ENSURE YOUR SUCCESS WITH- VIDEO GURU
VIDEO GURU
A COMPLETE VIDEO CLASS FOR YOUR PREPARATION
Subscribe BUTTON
BOOST YOUR PREPARATIONS WITH MAHENDRAS: STUDY MATERIAL, E-MICA, E-NEWS, BAGS & MUCH MORE. VISIT NOW: myshop.mahendras.c

16

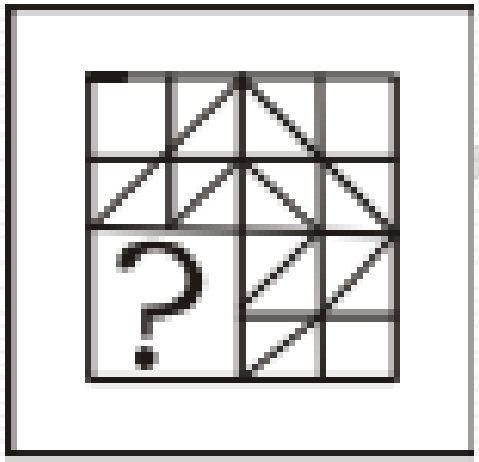

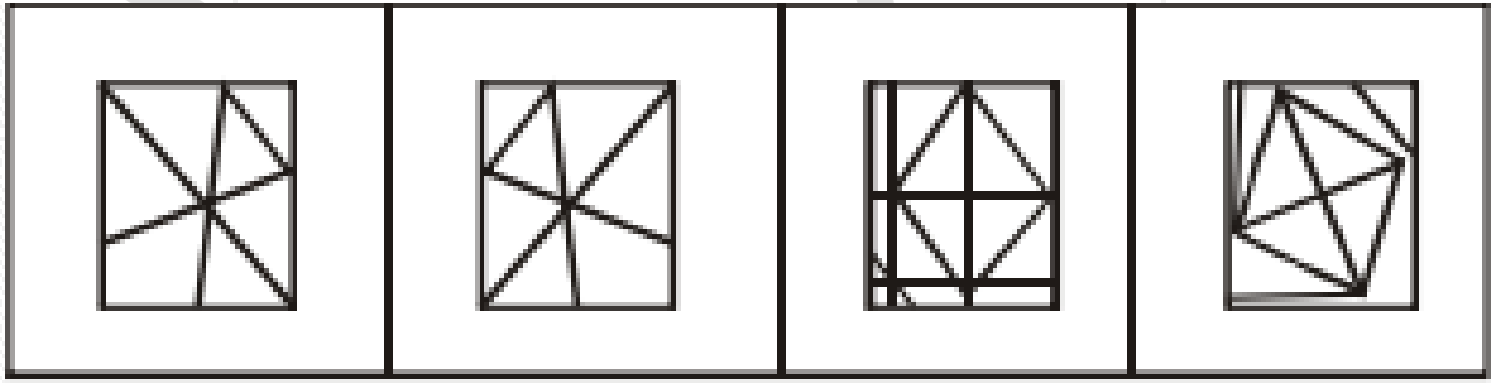

(A) (B) (C) (D)

Mahendra's
ENSURE YOUR SUCCESS WITH- VIDEO GURU
VIDEO GURU
A COMPLETE VIDEO CLASS FOR YOUR PREPARATION
Subscribe BUTTON
BOOST YOUR PREPARATIONS WITH MAHENDRAS: STUDY MATERIAL, E-MICA, E-NEWS, BAGS & MUCH MORE. VISIT NOW: myshop.mahendras.c

17

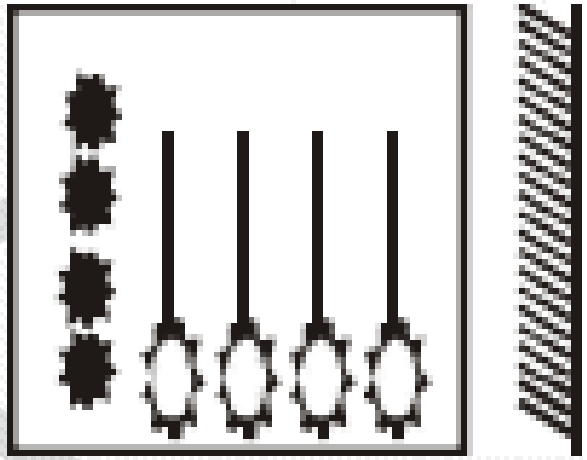

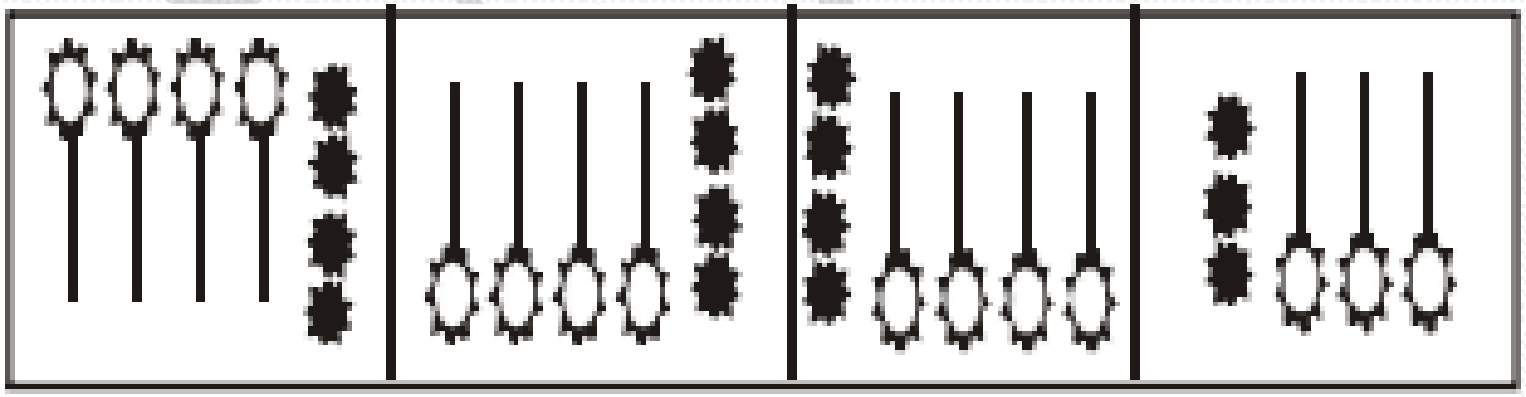

(A) (B) (C) (D)

Mahendra's ENSURE YOUR SUCCESS WITH- VIDEO GURU VIDEO GURU A COMPLETE VIDEO CLASS FOR YOUR PREPARATION
Subscribe BUTTON BOOST YOUR PREPARATIONS WITH MAHENDRAS: STUDY MATERIAL, E-MICA, E-NEWS, BAGS & MUCH MORE. VISIT NOW: myshop.mahendras.c

18

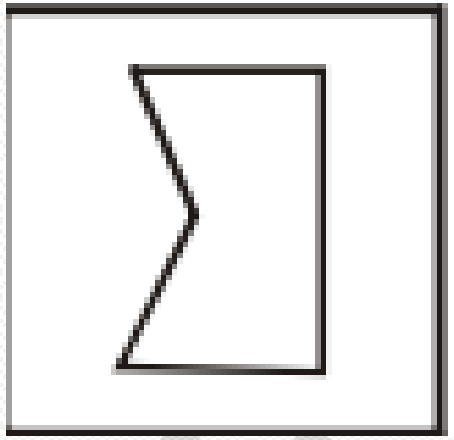

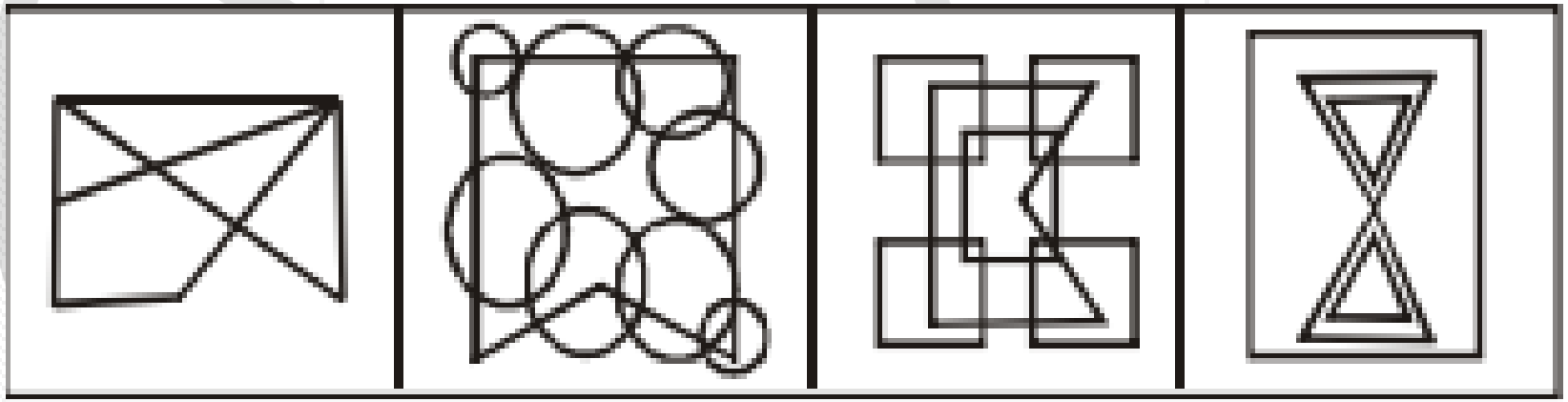

(A) (B) (C) (D)

Mahendra's ENSURE YOUR SUCCESS WITH- VIDEO GURU VIDEO GURU A COMPLETE VIDEO CLASS FOR YOUR PREPARATION
Subscribe BUTTON BOOST YOUR PREPARATIONS WITH MAHENDRAS: STUDY MATERIAL, E-MICA, E-NEWS, BAGS & MUCH MORE. VISIT NOW: myshop.mahendras.c

19

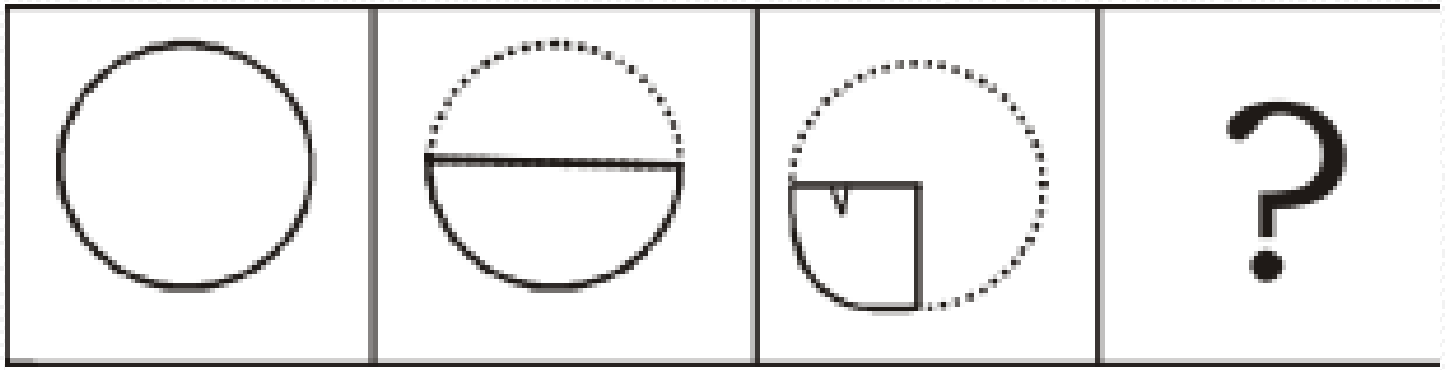

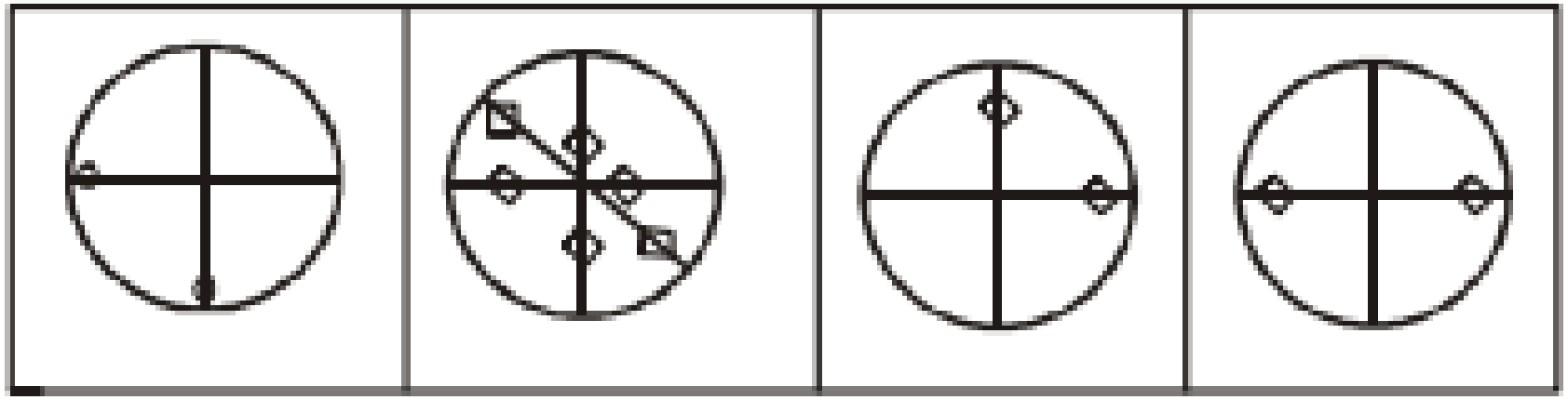

(A) (B) (C) (D)

Mahendra's ENSURE YOUR SUCCESS WITH- VIDEO GURU VIDEO GURU A COMPLETE VIDEO CLASS FOR YOUR PREPARATION
Subscribe BUTTON BOOST YOUR PREPARATIONS WITH MAHENDRAS: STUDY MATERIAL, E-MICA, E-NEWS, BAGS & MUCH MORE. VISIT NOW: myshop.mahendras.c

20

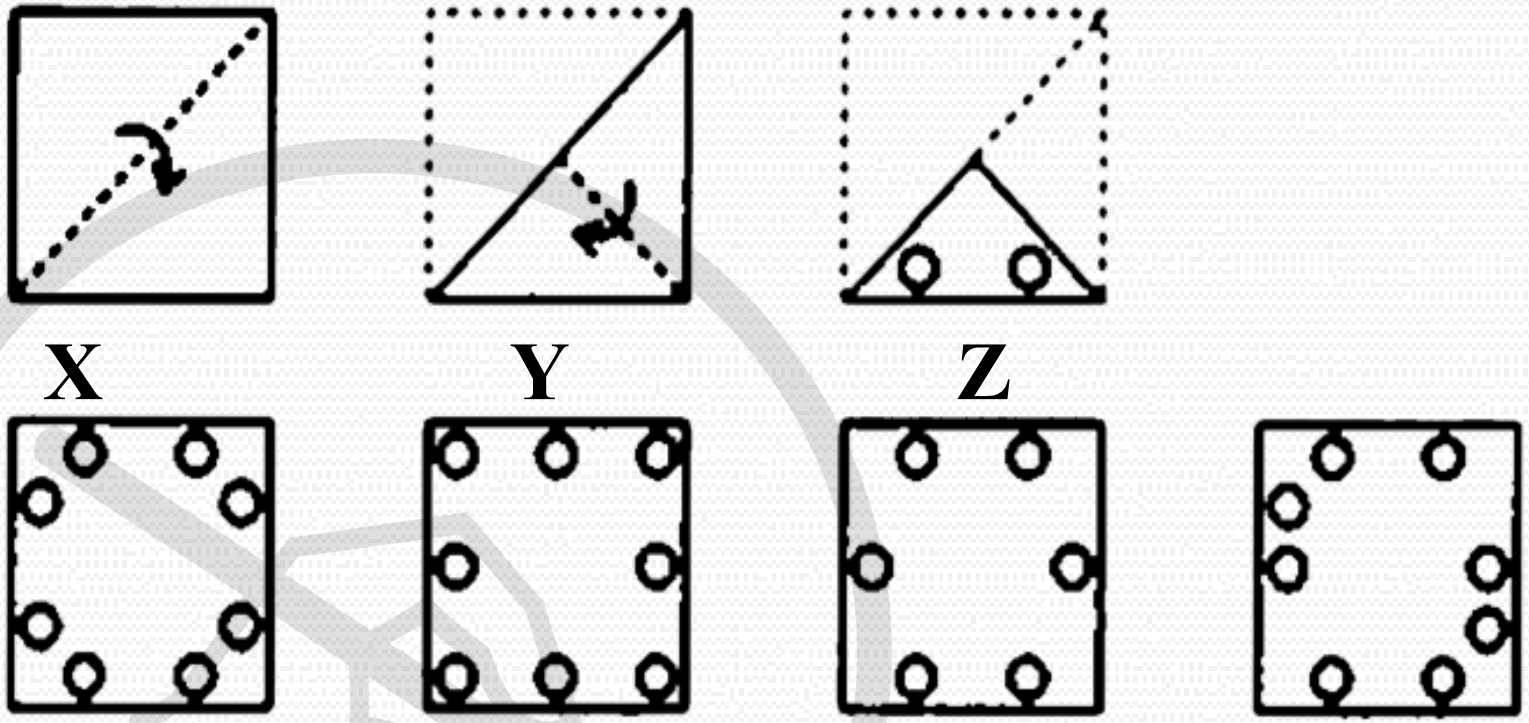

(a) (b) (c) (d)

Mahendra's
ENSURE YOUR SUCCESS WITH- VIDEO GURU
VIDEO GURU
A COMPLETE VIDEO CLASS FOR YOUR PREPARATION
Subscribe BUTTON
BOOST YOUR PREPARATIONS WITH MAHENDRAS: STUDY MATERIAL, E-MICA, E-NEWS, BAGS & MUCH MORE. VISIT NOW: myshop.mahendras.c

21

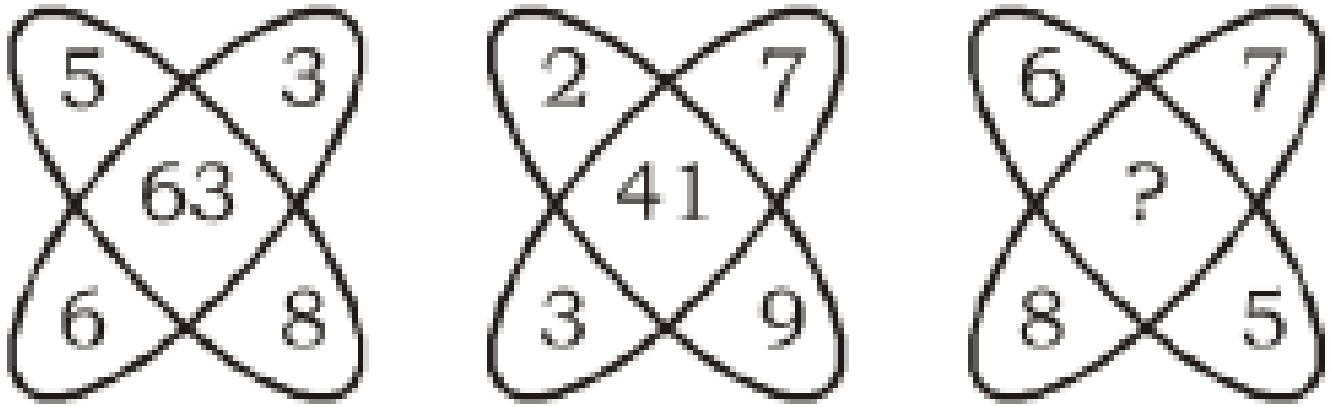

A. 82

B. 83

C. 86

D. 26

Mahendra's
ENSURE YOUR SUCCESS WITH- VIDEO GURU
VIDEO GURU
A COMPLETE VIDEO CLASS FOR YOUR PREPARATION
Subscribe BUTTON
BOOST YOUR PREPARATIONS WITH MAHENDRAS: STUDY MATERIAL, E-MICA, E-NEWS, BAGS & MUCH MORE. VISIT NOW: myshop.mahendras.c