डिजिटल GURU जी 2.0

REASONING

TRICK पे TRICK
COUNTING FIGURES
की

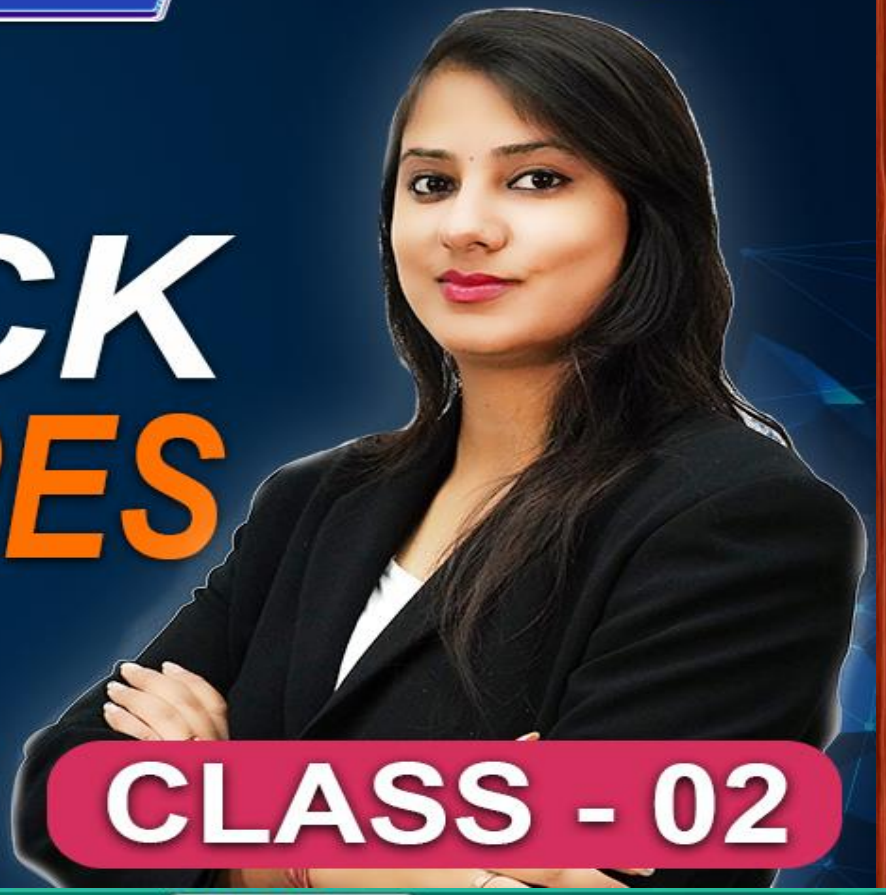

CLASS - 02

Mahendra's
ENSURE YOUR SUCCESS WITH- VIDEO GURU
VIDEO GURU
A COMPLETE VIDEO CLASS FOR YOUR PREPARATION
Subscribe BUTTON
BOOST YOUR PREPARATIONS WITH MAHENDRAS: STUDY MATERIAL, E-MICA, E-NEWS, BAGS & MUCH MORE. VISIT NOW: myshop.mahendras.c

How many Squares are there ?

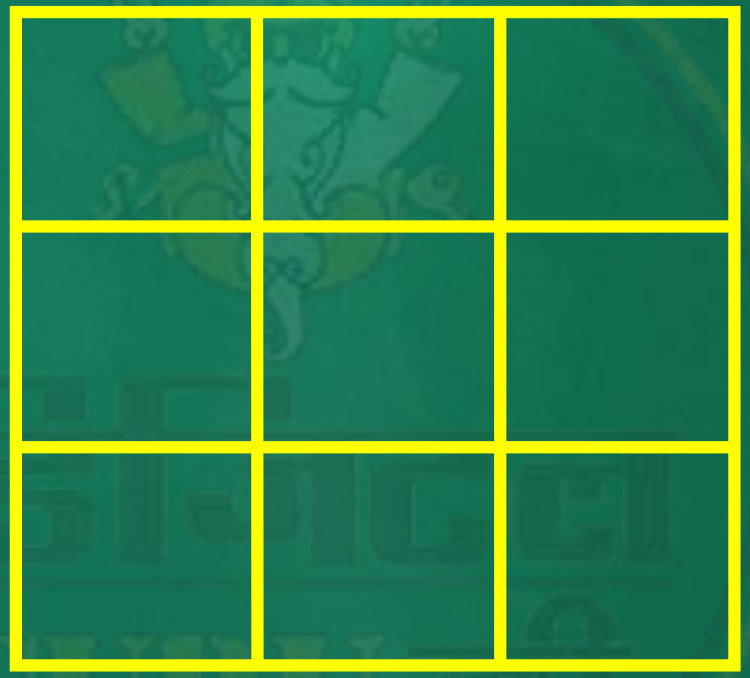

SQUARE TO SQUARE

A. 14

B. 19

C. 16

D. 18

Mahendra's ENSURE YOUR SUCCESS WITH- VIDEO GURU VIDEO GURU A COMPLETE VIDEO CLASS FOR YOUR PREPARATION
Subscribe BUTTON BOOST YOUR PREPARATIONS WITH MAHENDRAS: STUDY MATERIAL, E-MICA, E-NEWS, BAGS & MUCH MORE. VISIT NOW: myshop.mahendras.c

How many Squares are there ?

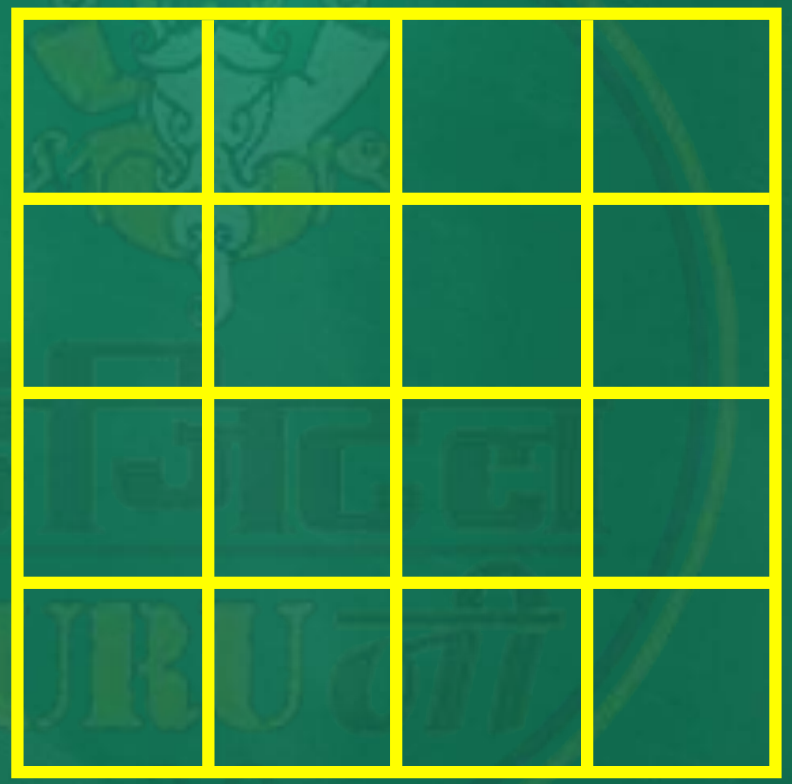

SQUARE TO SQUARE

A. 28

B. 32

C. 30

D. 34

Mahendra's ENSURE YOUR SUCCESS WITH- VIDEO GURU VIDEO GURU A COMPLETE VIDEO CLASS FOR YOUR PREPARATION
Subscribe BUTTON BOOST YOUR PREPARATIONS WITH MAHENDRAS: STUDY MATERIAL, E-MICA, E-NEWS, BAGS & MUCH MORE. VISIT NOW: myshop.mahendras.c

How many Squares are there ?

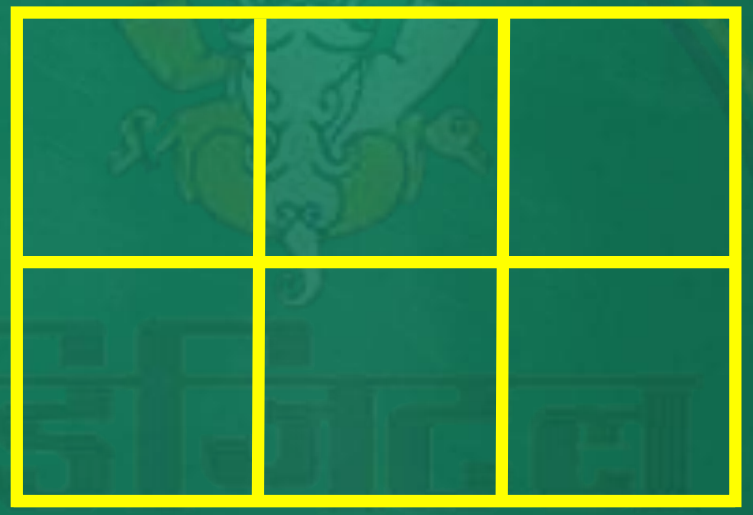

RECTANGLE TO SQUARE

A. 9

B. 10

C. 8

D. 12

Mahendra's ENSURE YOUR SUCCESS WITH- VIDEO GURU VIDEO GURU A COMPLETE VIDEO CLASS FOR YOUR PREPARATION
Subscribe BUTTON BOOST YOUR PREPARATIONS WITH MAHENDRAS: STUDY MATERIAL, E-MICA, E-NEWS, BAGS & MUCH MORE. VISIT NOW: myshop.mahendras.c

How many Squares are there ?

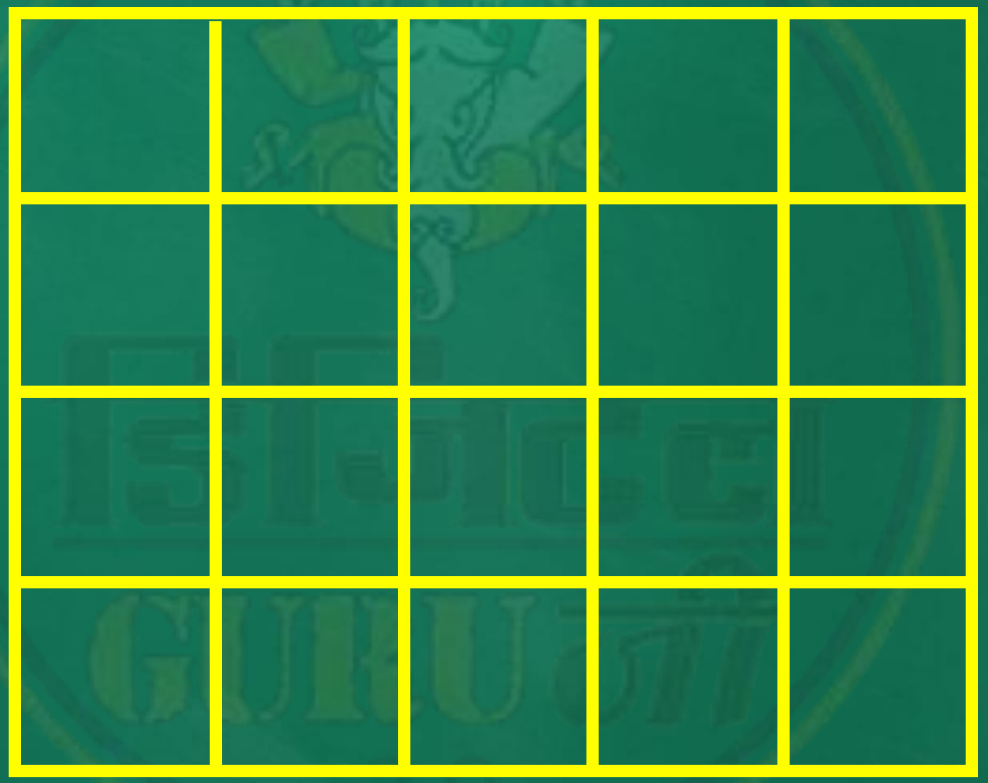

RECTANGLE TO SQUARE

A. 54

B. 55

C. 45

D. 40

Mahendra's ENSURE YOUR SUCCESS WITH- VIDEO GURU VIDEO GURU A COMPLETE VIDEO CLASS FOR YOUR PREPARATION
Subscribe BUTTON BOOST YOUR PREPARATIONS WITH MAHENDRAS: STUDY MATERIAL, E-MICA, E-NEWS, BAGS & MUCH MORE. VISIT NOW: myshop.mahendras.c

How many rectangle are there ?

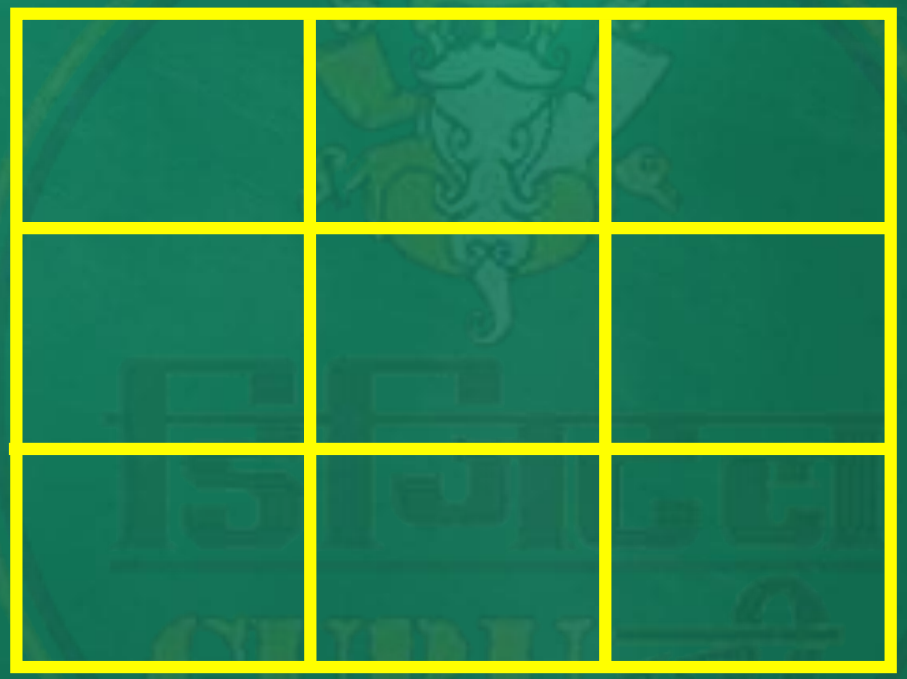

SQUARE TO RECTANGLE

A. 30

B. 38

C. 42

D. 36

Mahendra's ENSURE YOUR SUCCESS WITH- VIDEO GURU VIDEO GURU A COMPLETE VIDEO CLASS FOR YOUR PREPARATION
Subscribe BUTTON BOOST YOUR PREPARATIONS WITH MAHENDRAS: STUDY MATERIAL, E-MICA, E-NEWS, BAGS & MUCH MORE. VISIT NOW: myshop.mahendras.c

How many rectangle are there ?

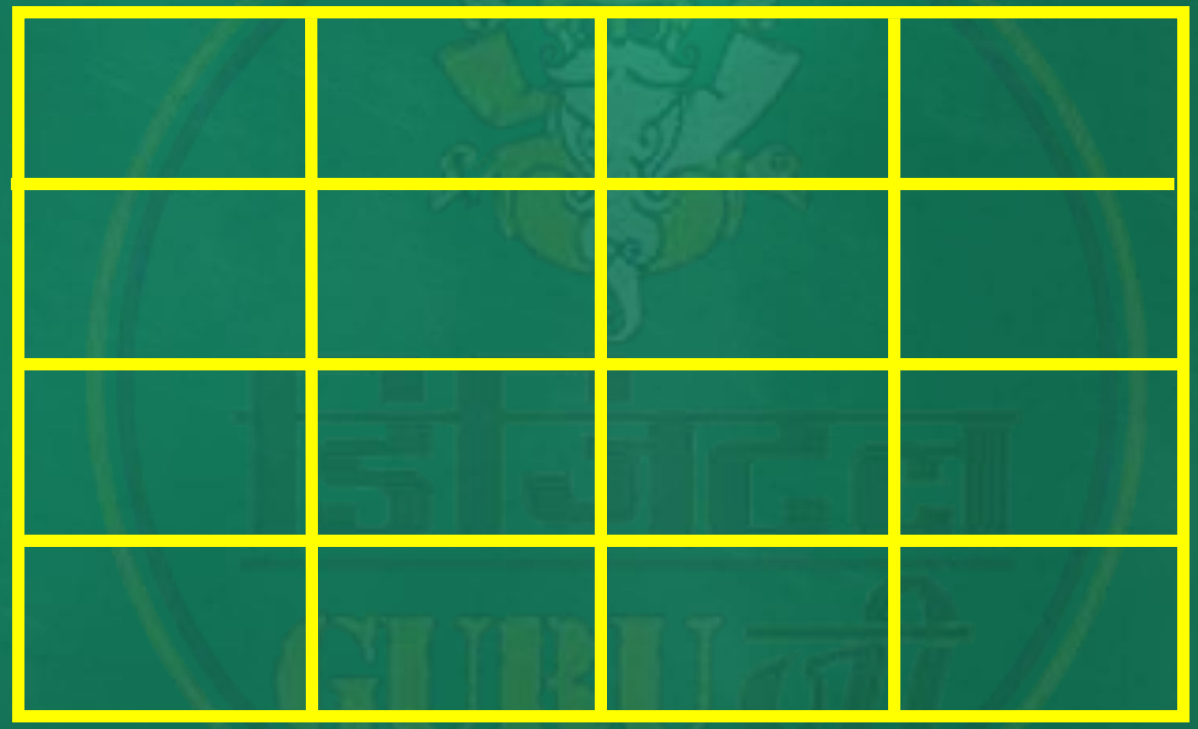

SQUARE TO RECTANGLE

A. 110

B. 120

C. 100

D. 130

Mahendra's ENSURE YOUR SUCCESS WITH- VIDEO GURU VIDEO GURU A COMPLETE VIDEO CLASS FOR YOUR PREPARATION
Subscribe BUTTON BOOST YOUR PREPARATIONS WITH MAHENDRAS: STUDY MATERIAL, E-MICA, E-NEWS, BAGS & MUCH MORE. VISIT NOW: myshop.mahendras.c

How many rectangle are there ?

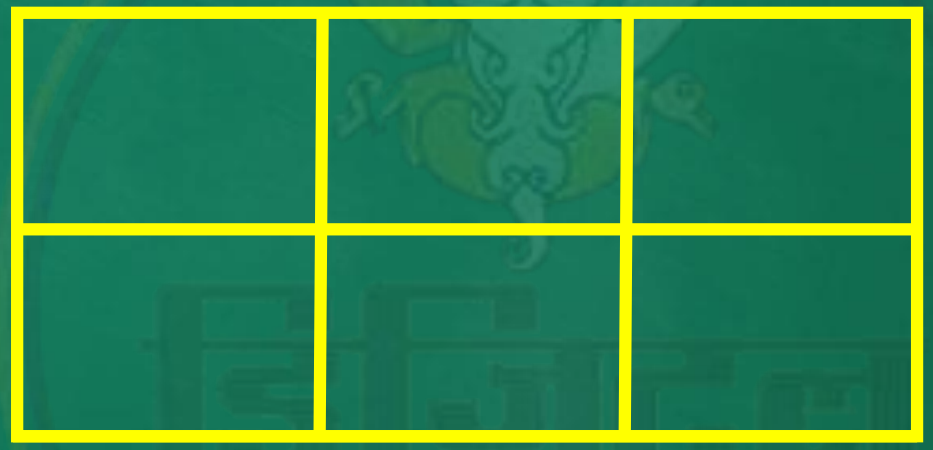

RECTANGLE TO RECTANGLE

A. 21

B. 20

C. 18

D. 26

Mahendra's ENSURE YOUR SUCCESS WITH- VIDEO GURU VIDEO GURU A COMPLETE VIDEO CLASS FOR YOUR PREPARATION
Subscribe BUTTON BOOST YOUR PREPARATIONS WITH MAHENDRAS: STUDY MATERIAL, E-MICA, E-NEWS, BAGS & MUCH MORE. VISIT NOW: myshop.mahendras.c

How many rectangle are there ?

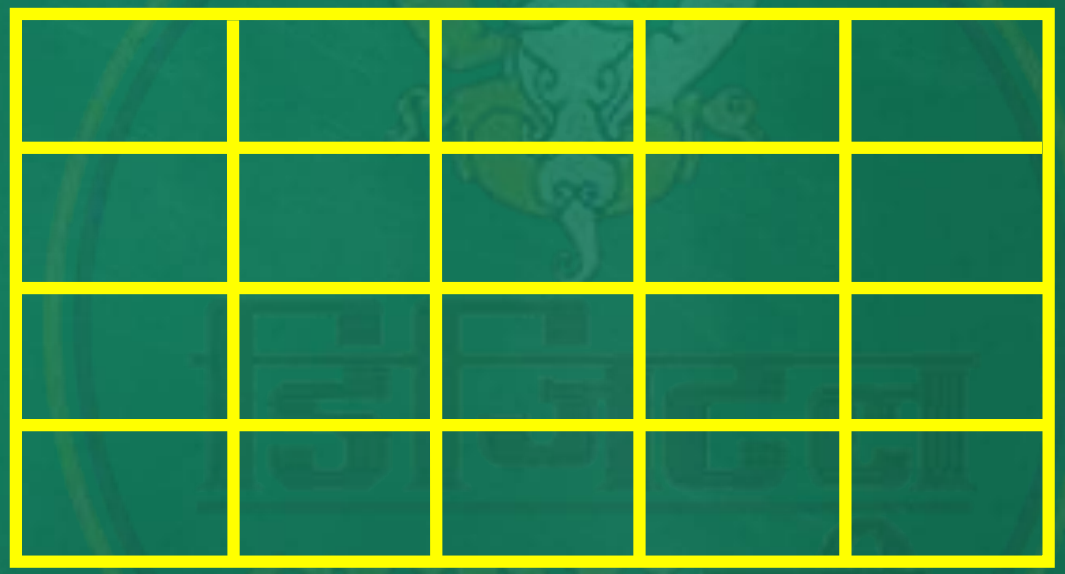

RECTANGLE TO RECTANGLE

A. 200

B. 160

C. 140

D. 150

Mahendra's ENSURE YOUR SUCCESS WITH- VIDEO GURU VIDEO GURU A COMPLETE VIDEO CLASS FOR YOUR PREPARATION
Subscribe BUTTON BOOST YOUR PREPARATIONS WITH MAHENDRAS: STUDY MATERIAL, E-MICA, E-NEWS, BAGS & MUCH MORE. VISIT NOW: myshop.mahendras.c

How many Squares are there ?

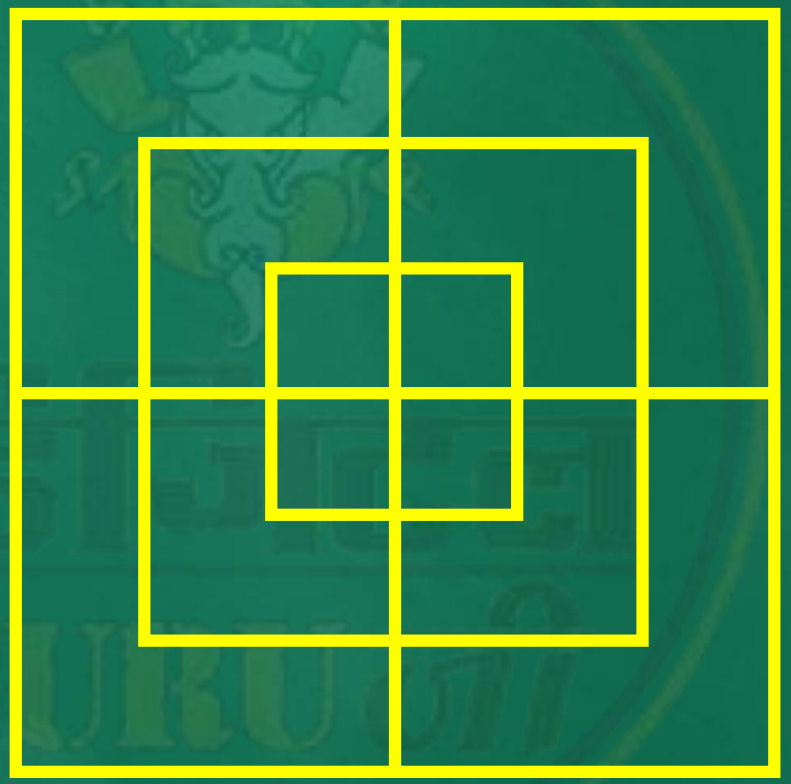

SQUARE TO SQUARE

A. 15

B. 20

C. 10

D. 30

Mahendra's ENSURE YOUR SUCCESS WITH- VIDEO GURU VIDEO GURU A COMPLETE VIDEO CLASS FOR YOUR PREPARATION
Subscribe BUTTON BOOST YOUR PREPARATIONS WITH MAHENDRAS: STUDY MATERIAL, E-MICA, E-NEWS, BAGS & MUCH MORE. VISIT NOW: myshop.mahendras.c

How many Squares are there ?

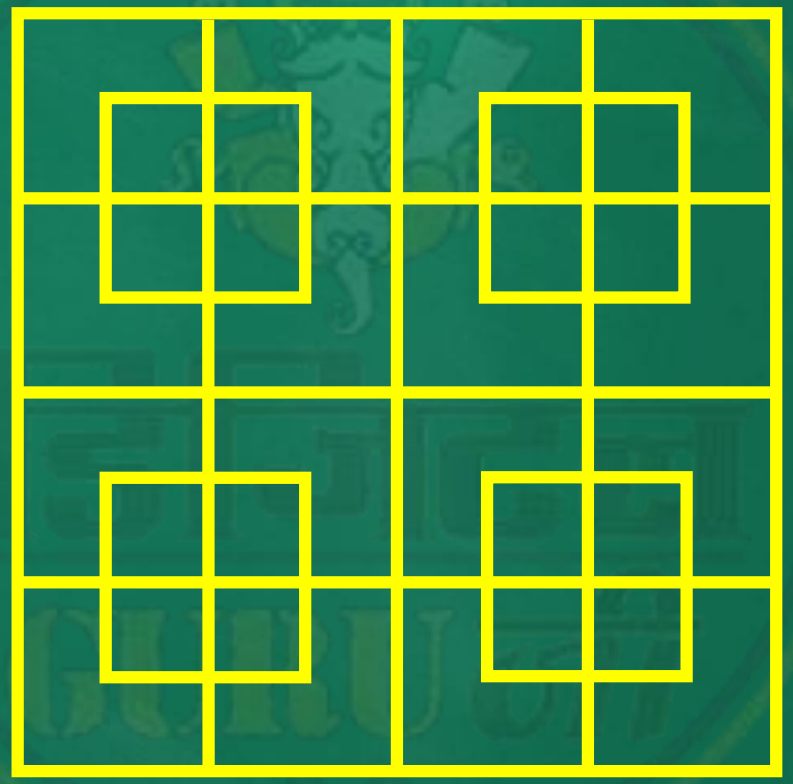

SQUARE TO SQUARE

A. 64

B. 55

C. 50

D. 45

Mahendra's ENSURE YOUR SUCCESS WITH- VIDEO GURU VIDEO GURU A COMPLETE VIDEO CLASS FOR YOUR PREPARATION
Subscribe BUTTON BOOST YOUR PREPARATIONS WITH MAHENDRAS: STUDY MATERIAL, E-MICA, E-NEWS, BAGS & MUCH MORE. VISIT NOW: myshop.mahendras.c

How many Squares are there ?

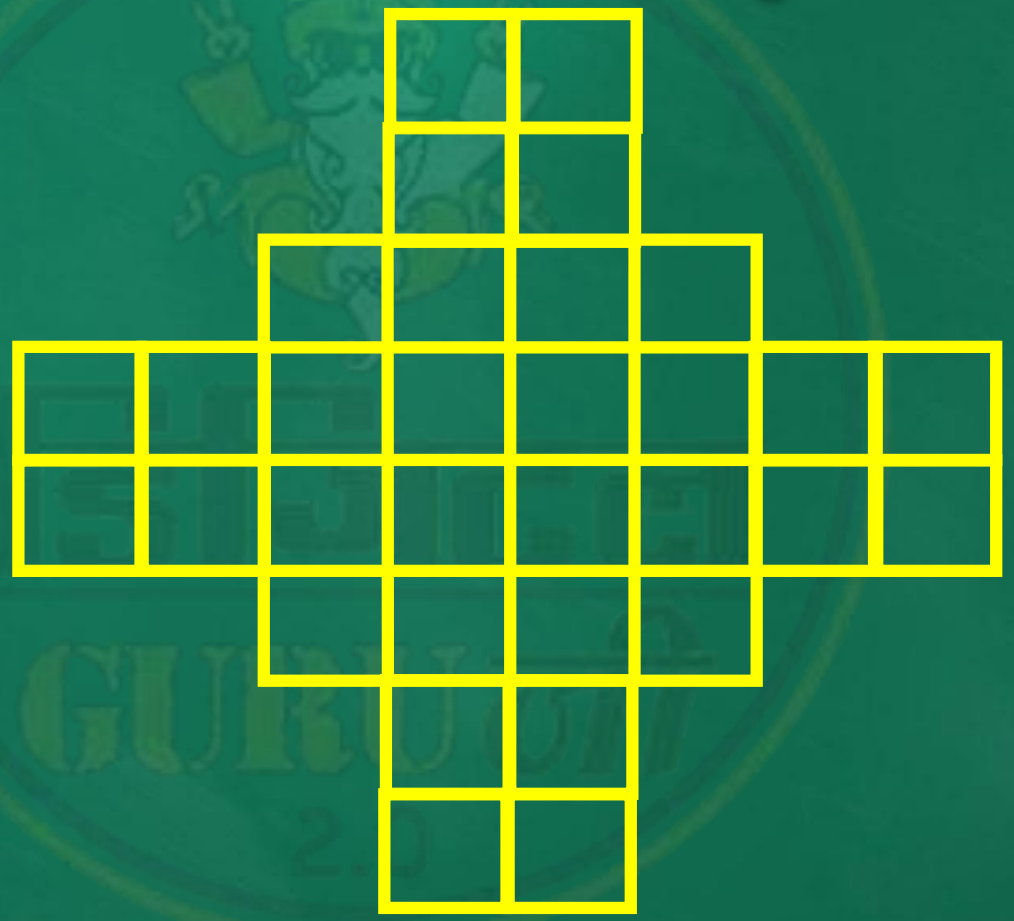

SQUARE TO SQUARE

A. 50

B. 56

C. 58

D. 54

Mahendra's ENSURE YOUR SUCCESS WITH- VIDEO GURU VIDEO GURU A COMPLETE VIDEO CLASS FOR YOUR PREPARATION
Subscribe BUTTON BOOST YOUR PREPARATIONS WITH MAHENDRAS: STUDY MATERIAL, E-MICA, E-NEWS, BAGS & MUCH MORE. VISIT NOW: myshop.mahendras.c

How many Squares are there ?

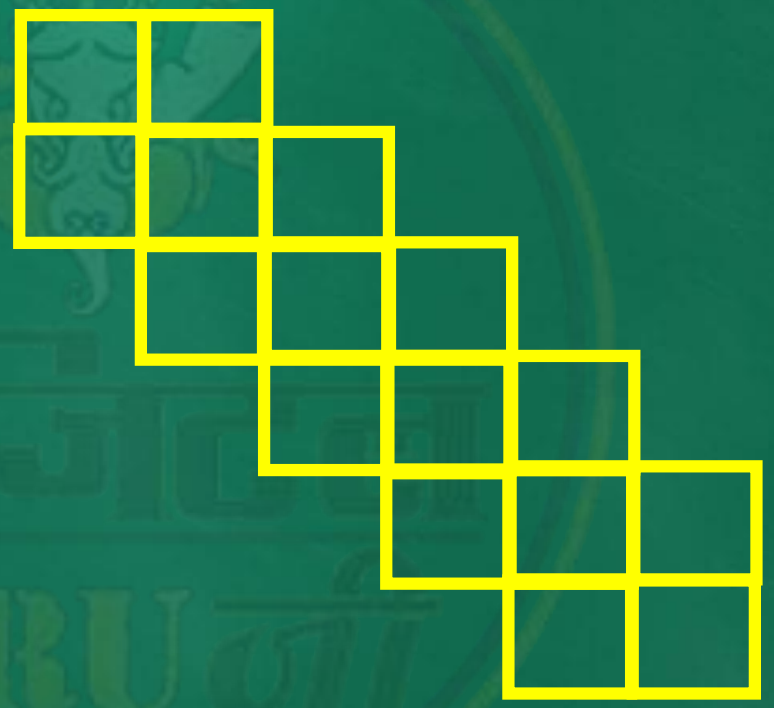

SQUARE TO SQUARE

A. 25

B. 21

C. 26

D. 20

Mahendra's ENSURE YOUR SUCCESS WITH- VIDEO GURU VIDEO GURU A COMPLETE VIDEO CLASS FOR YOUR PREPARATION
Subscribe BUTTON BOOST YOUR PREPARATIONS WITH MAHENDRAS: STUDY MATERIAL, E-MICA, E-NEWS, BAGS & MUCH MORE. VISIT NOW: myshop.mahendras.c

How many Squares are there ?

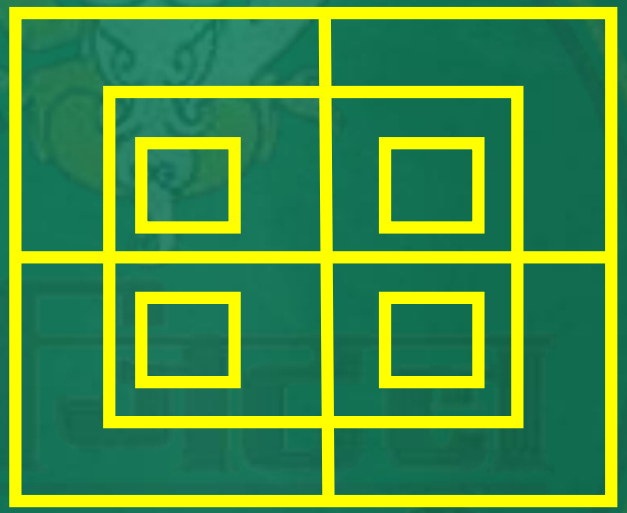

SQUARE TO SQUARE

A. 14

B. 10

C. 12

D. 15

Mahendra's ENSURE YOUR SUCCESS WITH- VIDEO GURU VIDEO GURU A COMPLETE VIDEO CLASS FOR YOUR PREPARATION
Subscribe BUTTON BOOST YOUR PREPARATIONS WITH MAHENDRAS: STUDY MATERIAL, E-MICA, E-NEWS, BAGS & MUCH MORE. VISIT NOW: myshop.mahendras.c

How many rectangles are there ?

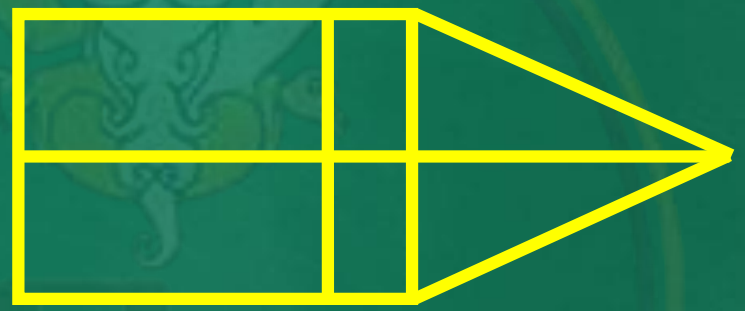

SQUARE TO SQUARE

A. 8

B. 9

C. 10

D. 11

Mahendra's ENSURE YOUR SUCCESS WITH- VIDEO GURU VIDEO GURU A COMPLETE VIDEO CLASS FOR YOUR PREPARATION
Subscribe BUTTON BOOST YOUR PREPARATIONS WITH MAHENDRAS: STUDY MATERIAL, E-MICA, E-NEWS, BAGS & MUCH MORE. VISIT NOW: myshop.mahendras.c

How many rectangles are there ?

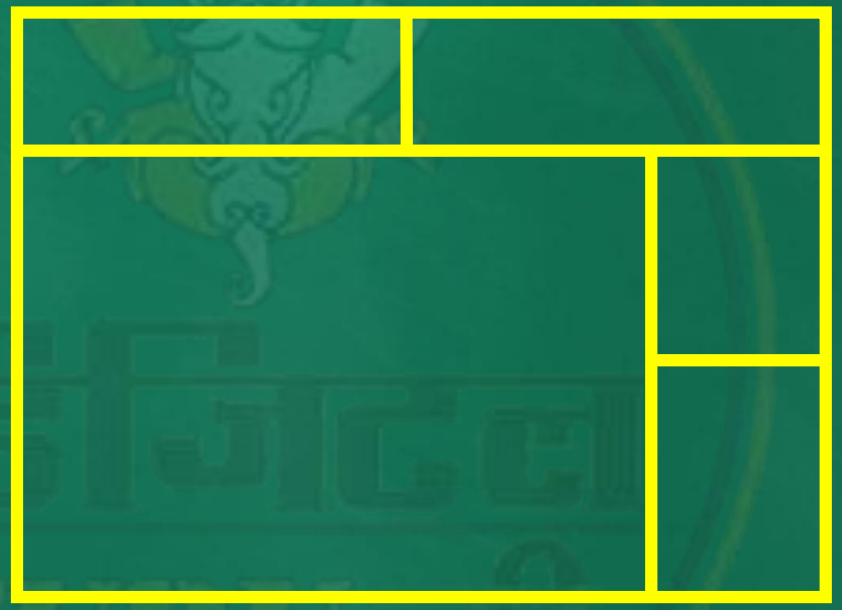

SQUARE TO SQUARE

A. 8

B. 9

C. 10

D. 11

Mahendra's ENSURE YOUR SUCCESS WITH- VIDEO GURU VIDEO GURU A COMPLETE VIDEO CLASS FOR YOUR PREPARATION
Subscribe BUTTON BOOST YOUR PREPARATIONS WITH MAHENDRAS: STUDY MATERIAL, E-MICA, E-NEWS, BAGS & MUCH MORE. VISIT NOW: myshop.mahendras.c

How many square are there in figure?

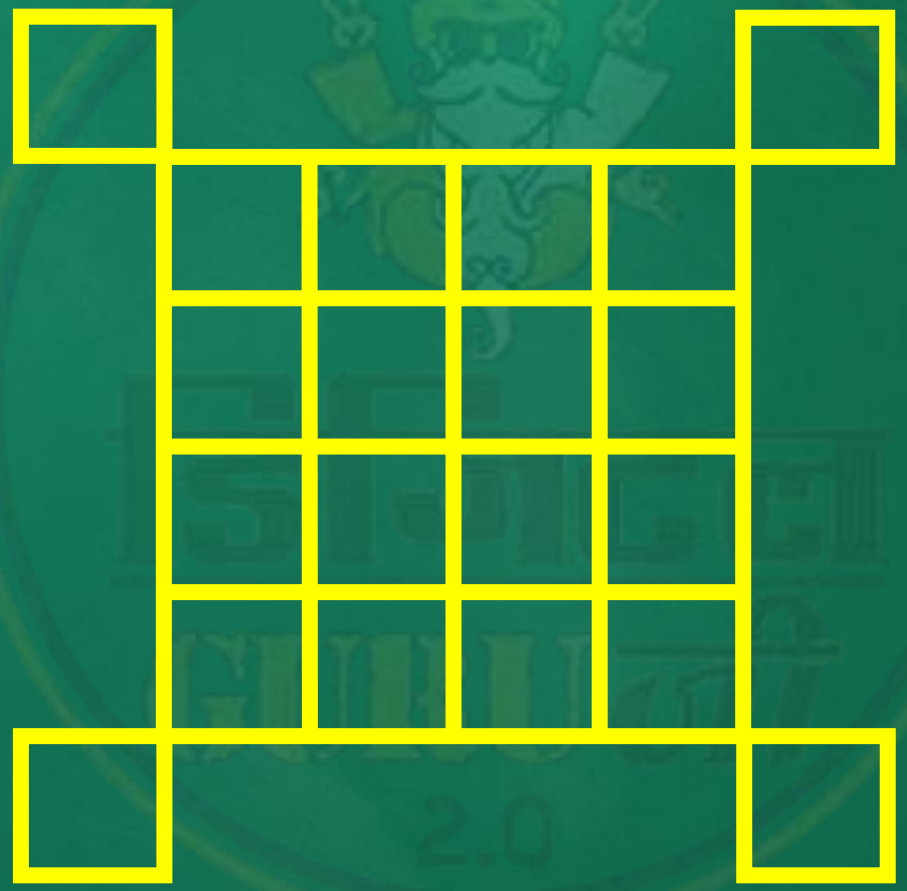

SQUARE TO SQUARE

A. 30

B. 32

C. 34

D. 36

Mahendra's ENSURE YOUR SUCCESS WITH- VIDEO GURU VIDEO GURU A COMPLETE VIDEO CLASS FOR YOUR PREPARATION
Subscribe BUTTON BOOST YOUR PREPARATIONS WITH MAHENDRAS: STUDY MATERIAL, E-MICA, E-NEWS, BAGS & MUCH MORE. VISIT NOW: myshop.mahendras.c

How many square are there in figure?

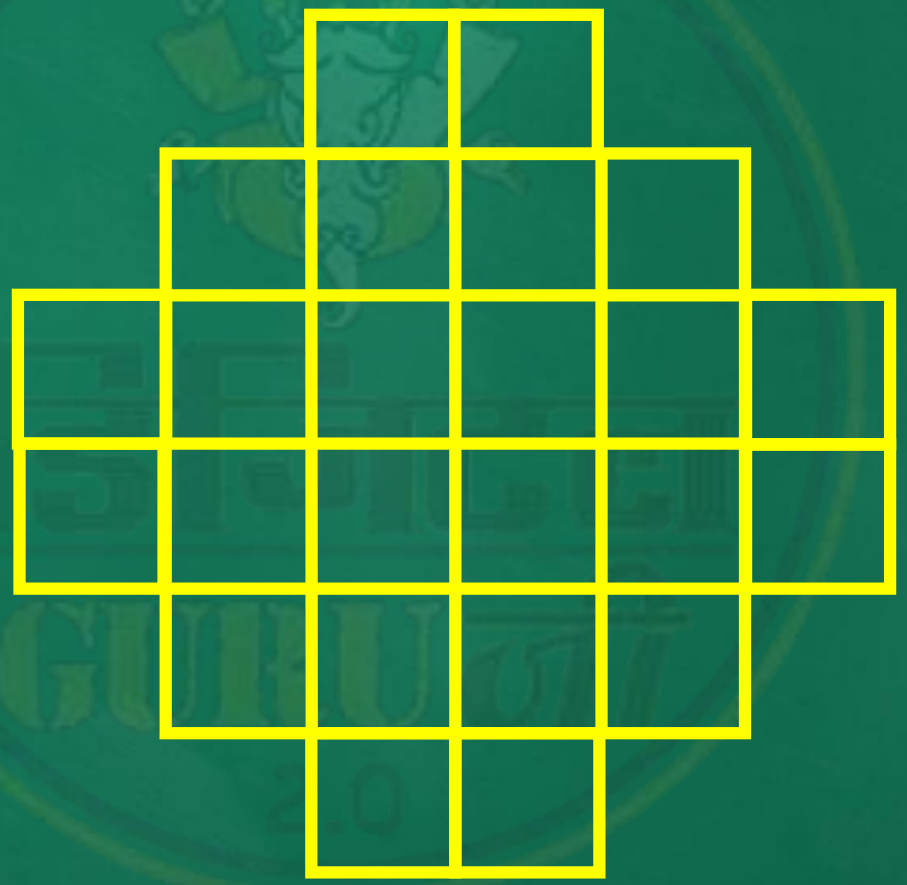

SQUARE TO SQUARE

A. 40

B. 42

C. 38

D. 44

Mahendra's ENSURE YOUR SUCCESS WITH- VIDEO GURU VIDEO GURU A COMPLETE VIDEO CLASS FOR YOUR PREPARATION
Subscribe BUTTON BOOST YOUR PREPARATIONS WITH MAHENDRAS: STUDY MATERIAL, E-MICA, E-NEWS, BAGS & MUCH MORE. VISIT NOW: myshop.mahendras.c